YESHIVA
TORAS CHAIM
TORAS EMES
KLURMAN
ELEMENTARY SCHOOL

Summer Review Program

Summer 2023/5783

Student's Name

_____

2022-2023 Grade

3rd Grade

Summer Math Reinforcement Packet

Students Entering into 4th Grade

Dear Parents,

Our third graders had a busy year learning new math skills. Mastery of all these **skills is extremely important in order to develop a solid math foundation.** The fourth grade math program will **add onto these third** grade skills, so any time spent learning or reinforcing these concepts will be very beneficial to your child. Each year builds upon the previous year's skills in math. **Student mastery of the basic math skills is as important to success in future mathematical procedures and reasoning as learning the alphabet is to reading and writing.**

While summer is a time to relax from the rigors of school, it is important to review and practice the math concepts from the previous year. Have your child complete one page (one side), three times a week of the math packet. Your child will receive a reward for completing the packet, but the biggest reward of all will be being ready for fourth grade! Please return this completed packet in August to your fourth grade **teacher**.

Here are some suggested websites for learning and reinforcement of math skills:

www. ixl.com/math; www.harcourtschool.com; www.aplusmath.com; www.eduplace.com; www.khanacademy.com; www.mathgames.com

Thank you for assisting us in educating your children. If you have any questions or concerns, please feel free to contact us.

Have a wonderful summer,

Rabbi Kalman Baumann - Principal

Dr. Gur Berman - General Studies Principal

Mrs. Jodi Tuchinsky - Math Department Head

Entering 4th Grade Summer Math Packet

First Name: _____ **Last Name:** _____

4th Grade Teacher: _____

I have checked the work completed: _____
Parent Signature

DO NOT use a calculator when completing this packet.

1. Write the products: Practice any you do not know quickly.

4	8	11	2	2	7	10	12	6	5	9	5	0
x2	x4	x2	x5	x3	x5	x3	x4	x3	x4	x4	x3	x2
3	9	2	5	7	10	6	5	11	1	4	8	11
x3	x5	x7	x5	x4	x4	x4	x2	x5	x3	x5	x2	x4
6	8	6	3	9	10	12	3	7	4	9	4	12
x5	x4	x2	x4	x3	x2	x3	x5	x3	x4	x2	x3	x2

2. Mrs. Count was born in the year one thousand, nine hundred forty-two. In what year was she born?
   A. 1429
   B. 1492
   C. 1924
   D. 1942

3. Which correctly completes the number sentences? 53,277 < _____
   A. 49,999
   B. 50,400
   C. 52,388
   D. 61,003

4. Which number is fifty-two thousand, three hundred nine?
   A. 5,239
   B. 52,039
   C. 52,309
   D. 52,390

5. What is the digit in the ten-thousands place of the number 68,173?
   A. 1
   B. 6
   C. 8

6. What is the place value of the 8 in the number 5,280?
   A. ones
   B. tens
   C. hundreds
   D. thousands

7. Which number is equal to 5,912?
   A. 5 hundreds, 9 tens, and 12 ones
   B. 5 thousands, 91 hundreds, and 12 ones
   C. 5 thousands, 9 hundreds, and 12 ones
   D. 5 thousands, 9 hundreds, 1 ten, and 2 ones

8. The number 9,036 is equal to which of the following?
   A. $900 + 30 + 6$
   B. $90 + 30 + 6$
   C. $9000 + 30 + 6$

9. Which number means 7 thousands, 4 tens and 5 ones?
   A. 745
   B. 7,045
   C. 7,450

10. Which number goes in the blank to make the statement below true?
    5,642 < _____ < 6,633
    A. 6,931
    B. 5,610
    C. 6,745
    D. 5,841

11. When counting by 6's, which of the following patterns is correct?
    A. 0, 6, 12, 16, 22, 28, 34
    B. 0, 6, 12, 18, 25, 31, 37
    C. 0, 6, 12, 18, 24, 30, 36

12. What number comes next in this pattern 41, 43, 45, 47, _____?
    A. 48
    B. 49
    C. 50

13. Which number can be shared in two equal groups with no remainder?
    A. 85
    B. 490
    C. 223

14. Martina has a new box of 64 crayons. She drops the box and 17 crayons are broken. How many crayons are **NOT** broken?
    A. 47 crayons
    B. 57 crayons
    C. 53 crayons
    D. 81 crayons

15. How much is 2,470 + 1,423? Show your work.
   A. 1,053
   B. 3,763
   C. 3,893

Remember "bottom bigger better borrow" when subtracting. Do you need to borrow from the tens?

16a. 82 subtract 65 =
   A. 17
   B. 23
   C. 27
   D. 13

16b. 61 subtract 18 =
   A. 52
   B. 57
   C. 43
   D. 47

17a. 80 subtract 34 =
   A. 54
   B. 46
   C. 56

17b. 85 subtract 64 =
   A. 19
   B. 21
   C. 11

18. How much are 8,965 subtracting 3,525? Show your work.
   A. 5,440
   B. 5,480
   C. 6,440
   D. 12,490

19. The lunchroom serves only hamburgers and pizza on Mondays. Last Monday, 314 students bought a lunch. There were 97 students who bought hamburgers. Which of the following is *closest* to the number of students who bought pizza?
   A. 100 students
   B. 200 students
   C. 300 students
   D. 400 students

20. The best estimate of the sum of 389 and 403 is:
   A. 600
   B. 700
   C. 800
   D. 900

21. Which division statement is related to 6 x 4?
   A. 24 divided by 4
   B. 64 divided by 4
   C. 10 divided by 6
   D. 24 divided by 3

22. The division 354 divided by 6 can be used to solve which of the following problems?
   A. How many school children there will be if 6 new students enroll at a school with 354 students?
   B. How many school children will there be in a school if 6 students move away from a school with 354 students?
   C. How many tables for 6 are needed to sit 354 people?
   D. How many celery plants are planted in 6 rows if each row has 354 plants?

23. There are 36 pieces of gum in a bag. Mom empties the bag by giving 6 pieces to each of her children. How many children does she have?
   A. 36 divided by 6 = 6 children
   B. 36 + 6 = 42 children
   C. 36 divided by 9 = 4 children
   D. 36 – 30 = 6 children

24. A classroom has 5 rows of desks with 5 desks in each row. Which number sentence shows how to figure this out?
   A. 5 + 5 = 10 desks
   B. 5 x 5 = 25 desks
   C. 2 x 5 = 10 desks
   D. 5 divided by 5 = 25 desks

25. Which of the following is a true statement?
   A. 8 x 2 = 4 x 4
   B. 1 x 1 = 1 + 1
   C. 10 x 3 = 10 + 10
   D. 6 x 6 = 5 x 5 +1

26. There are 8 socks in Vic's drawer. How many pairs are there?
   A. 2
   B. 3
   C. 4
   D. 16

27. Which of the following is true?
   A. 6 x 3 = 4 x 4
   B. 20 – 5 = 19 – 3
   C. 9 + 8 = 10 + 7
   D. 2 x 3 = 2 + 3

28. Which multiplication fact can be used to find the answer to 56 ÷ 7?
   A. 7 x 5
   B. 7 x 8
   C. 56 x 7

29. Susie wants to share 30 candies among 6 friends. How many candies will each friend get?
   A. 8
   B. 7
   C. 6
   D. 5

30. What is the missing number in the problem 54 divided by _____ = 6?
   A. 7
   B. 8
   C. 9

31. What is the missing number in the problem 7 x _____ = 56
   A. 7
   B. 8
   C. 9

32. Solve this problem in your head: 500 x 6 =
   A. 300
   B. 530
   C. 3000

33. John had exactly 32 pennies. He sorted the pennies into stacks of 5 pennies each. How many pennies were left over?
   A. 37
   B. 6
   C. 2
   D. 0

34. 27 students want to join teams for relay races. Each team must have 4 students. How many complete teams can be made? Would any students be left out, if any?
   A. 5 complete teams with 2 students left out
   B. 6 complete teams with 3 students left out
   C. 7 complete teams with 0 students left out

35. May has 10 eggs that she can use to make cookies for the bake sale. Each cookie recipe calls for 3 eggs. How many full recipes can she make and how many eggs will be left over, if any?
   A. 2 full recipes with 4 eggs left over
   B. 3 full recipes with no eggs left over
   C. 3 full recipes with 1 egg left over

36. Which picture represents the equation 12 ÷ 3 = 4?

a 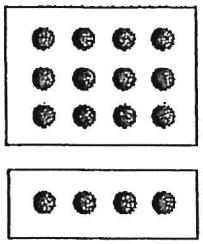

b 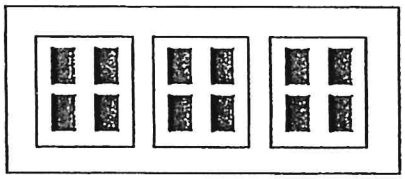

c 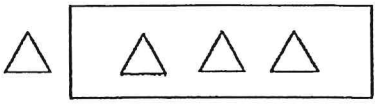

37. A teacher marks 10 of her students' tests every half hour. It takes her one and one half hours to mark all her students' tests. How many students are in her class?
   A. 5
   B. 15
   C. 20
   D. 30

38.

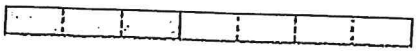

What fraction is shown by this strip?

A. $\frac{3}{4}$ B. $\frac{3}{6}$ C. $\frac{3}{7}$

39.

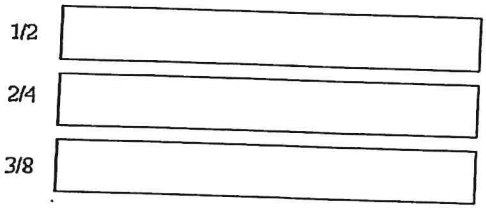

Which of these two fractions are equivalent? Draw fraction strips to help you figure this out.

$\frac{1}{2}$ $\frac{2}{4}$ $\frac{3}{8}$

A. $\frac{1}{2}=\frac{2}{4}$ B. $\frac{1}{2}=\frac{3}{8}$ C. $\frac{2}{4}=\frac{3}{8}$

40. Since 4 x 10 = 40, and 40 x 5 = 200, then which of the following is true?
A. 14 x 45 = 200
B. 4 x 10 x 40 = 200
C. 4 x 10 x5 = 200
D. 40 x 10 x 5 = 200

41.

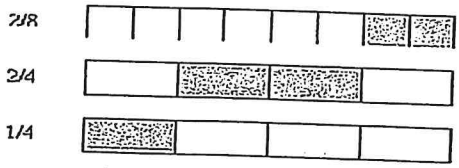

Which two of these fractions are equivalent?

A. $\frac{2}{8}=\frac{2}{4}$ B. $\frac{2}{8}=\frac{1}{4}$ C. $\frac{2}{4}=\frac{1}{4}$

42. Which set shows fractions ordered from least to greatest? Draw a picture.
A. $\frac{1}{4}, \frac{1}{2}, \frac{6}{8}$

B. $\frac{1}{2}, \frac{1}{4}, \frac{1}{8}$

C. $\frac{1}{2}, \frac{2}{4}, \frac{3}{8}$

43.

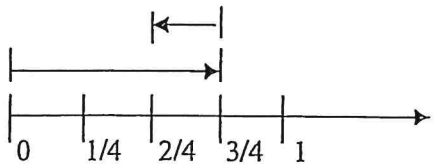

Which number sentence is best represented by the model below?

A. ¼ + 2/4 = ¾
B. ¾ - ¼ = ¾
C. ¾ - ¼ = 2/4
D. ¾ + 2/4 = ¾

44. Which group of fractions is in order from least to greatest? Draw a picture.
A. 2/2, 3/8, 3/4
B. 2/2, 3/4, 3/8
C. 3/4, 3/8, 2/2
D. 3/8, 3/4, 2/2

45. Which set shows fractions ordered from least to greatest? Draw a picture.
A. 1/4 , 1/2 , 6/8
B. 1/2 , 1/4 , 1/8
C. 1/2 , 2/4 , 3/8

46. Insert <, >, or = in the following blank lines. Draw a picture to help you.

A. 1/5 _____ 1/9
B. 1/6 _____ 1/3
C. 4/5 _____ 2/5
D. 1/2 _____ 2/4
E. 2/6 _____ 4/6

47. How many half dollars are there in $4.50?
A. 9 half dollars
B. 18 half dollars
C. 10 half dollars

48. Ben, Susan, Alex and Tonya each received 1/□ of a dollar. How much is that?
A. $25
B. $.025
C. $0.25
D. $2.5

49. Eva has $4.00 to spend on apples. Each apple costs $0.50. How many apples can Eva buy?
A. 2
B. 4
C. 6
D. 8

50. Which coins does 0.50 and 0.25 represent?
A. 2 quarters and 2 dimes
B. 1 nickel and 1 quarter
C. 1 half dollar and 1 quarter
D. 5 dimes and 1 nickel

51. Ron, Nita, Donna and David shared $1.00 equally. What was the exact amount each one received?
   A. $0.25
   B. $0.30
   C. $0.50
   D. $0.75

52. Michelle has a string which is 3 feet and 8 inches long and John has a string which is two feet and six inches long. How much longer is Michelle's string?

   A. 2 inches
   B. 10 inches
   C. 1 foot and 2 inches
   D. 1 foot and 10 inches

53. _____ days in a week
   _____ months in a year
   _____ hours in a day
   _____ minutes in an hour
   _____ inches in a foot
   _____ feet in a yard
   _____ ounces in a pound
   _____ seconds in a minute
   _____ weeks in a year

54. Mike began his bike ride at 2:40 p.m. and finished the ride at 3:20 p.m. How many minutes did Mike ride?

   A. 20 minutes
   B. 40 minutes
   C. 60 minutes

55.

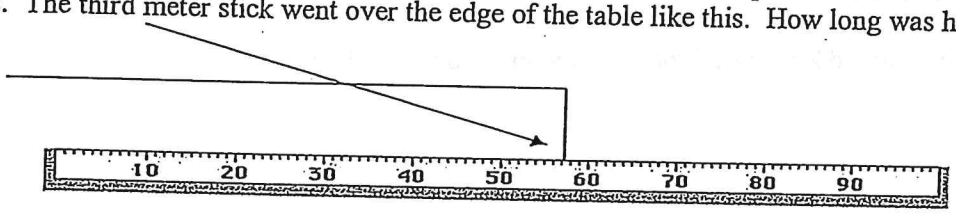

Beth was using meter sticks to measure a long table in her classroom. She put the meter sticks end to end three times. The third meter stick went over the edge of the table like this. How long was her table?

   A. 3 Meters
   B. 58 Centimeters
   C. 58 Meters
   D. 2 Meters 58 Centimeters

56. What is the date two weeks after June 8?

JUNE

Sun	Mon	Tue	Wed	Thu	Fri	Sat
1	2	3	4	5	6	7
8	9	10	11	12	13	14
15	16	17	18	19	20	21
22	23	24	25	26	27	28
29	30	31				

   A. June 10
   B. June 15
   C. June 22

57. Mary has a piano recital on May 25. Today is April 28. How long must she wait before the recital day?

APRIL						
Sun	Mon	Tue	Wed	Thu	Fri	Sat
	1	2	3	4	5	6
7	8	9	10	11	12	13
14	15	16	17	18	19	20
21	22	23	24	25	26	27
28	29	30				

MAY						
Sun	Mon	Tue	Wed	Thu	Fri	Sat
			1	2	3	4
5	6	7	8	9	10	11
12	13	14	15	16	17	18
19	20	21	22	23	24	25
26	27	28	29	30	31	

A. 3 weeks 2 days
B. 3 weeks 6 days
C. 4 weeks 2 days

58.

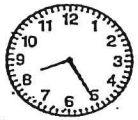

Joey is meeting Tom at the movies at 1:45. The clock below shows what time it is now. How much time does Joey has to wait before he meets Tom?

A. 4 hours 45 minutes
B. 5 hours 20 minutes
C. 7 hours 20 minutes

59. Kim's little sister just turned 2 years old today. How many months old is her little sister?
A. 2 months
B. 12 months
C. 24 months

60. Eric's disk measures 27 inches. How many feet and inches is that?
A. 1 foot 3 inches
B. 2 feet 3 inches
C. 2 feet 7 inches

61. Which of the following represents the *greatest* length?
A. 10 inches
B. 1 ½ inches
C. 1 ½ feet
D. 1 foot

62. Which of the following is the shortest measurement?
A. 1 yard
B. 2 feet
C. 26 inches
D. 1 foot 10 inches

63. Write the products. Any that you do not know quickly, practice.

9	7	5	2	6	7	3	4	5	8	3	11	5
x8	x6	x10	x7	x9	x7	x8	x6	x9	x7	x9	x7	x7

9	2	6	4	5	6	4	8	10	3	7	4	7
x6	x9	x7	x11	x6	x8	x9	x8	x8	x6	x8	x7	x9

2	3	9	8	2	3	9	7	0	2	5	4	6
x6	x12	x9	x6	x8	x6	x7	x8	x9	x12	x8	x9	x6

64.

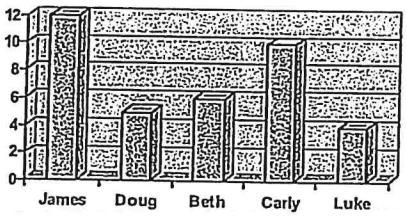

The graph below shows the number of pet fish owned by 5 friends.

Pet Fish Owned

What was the minimum number of fish owned by one friend?

A. 12
B. 10
C. 4
D. 2

What was the maximum number of fish owned by one friend?

A. 12
B. 10
C. 4
D. 2

65. It took Lily 35 hours to drive from Michigan to Texas. How many days and hours did she drive?

A. 1 day 11 hours
B. 1 day 19 hours
C. 3 days 5 hours

66. Brad can long jump 1 meter 9 centimeters. How many centimeters is that?

A. 19 centimeters
B. 109 centimeters
C. 1,009 centimeters

67. Which temperature is hotter than the boiling point of water?

A. 58° C
B. 98° C
C. 107° C

68. Chris just put his grape juice in the freezer to make Popsicles. At what temperature will the Popsicles start to freeze?
   A. 32° F
   B. 0° F
   C. -32° F

69. Brandon and Ashley are building a snowman on their day off of school. Which is the best estimate of the outdoor temperature?
   A. 20° C
   B. 35° C
   C. 45° C

70. Which thermometer shows the boiling point of water?

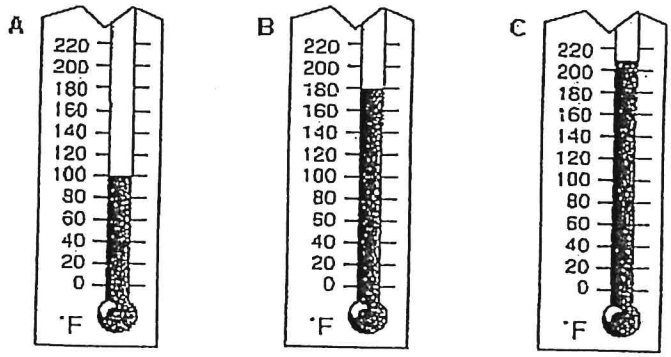

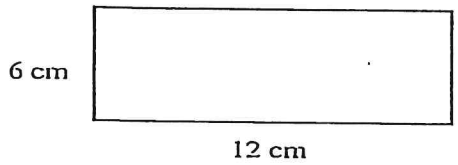

71. What is the perimeter of the above rectangle?
   A. 18 cm
   B. 30 cm
   C. 36 cm

72. What is the area of the above rectangle?
   A. 36 square cm
   B. 72 square cm
   C. 36 square cm
   D. 18 cm

73. Draw a rectangle with one side 1 inch and the other side of 3 inches. Then find the perimeter of the rectangle.

   A. 3 inches
   B. 4 inches
   C. 6 inches
   D. 8 inches

74. Find the difference: Remember "bottom bigger better borrow" For example: 52 – 16, the 2 is bigger than the 6, so you need to borrow from the 5 (tens).

28	34	47	75	64	41	69
- 9	- 7	-19	-37	-14	- 9	- 5

75.

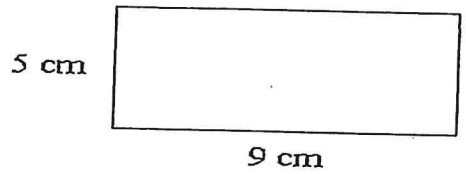

What is the area of this rectangle?

A. 14 cm
B. 14 cm^2
C. 45 cm
D. 45 cm^2

76. Which of these squares is closer to 1 square centimeter? A or B

a.

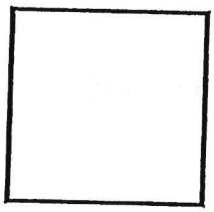

b.

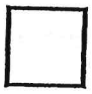

77. Victor told his friend Kyle that his family moved to Michigan three years and two months ago. Kyle said his family has been living in Michigan for eight years and seven months. How much longer has Kyle's family been living in Michigan than Victor's family?
A. 5 years and 5 months
B. 8 years and 7 months
C. 11 years and 9 months

78. Brian's dad gave him a board that was four feet long and asked Brian to cut off six inches. How long should the board be when Brian finishes cutting it?
A. 30 inches
B. 42 inches
C. 48 inches

79. In gym, Joe jumped 3 feet 4 inches in the long jump. Bob jumped 4 feet 6 inches. How much longer was Bob's jump than Joe's jump?
A. 1 foot 2 inches
B. 2 feet 1 inch
C. 7 feet 10 inches

80. Mary worked on homework for 20 minutes on Tuesday. She worked on homework for 1 hour and 45 minutes on Wednesday. How much time did she spend doing homework all together on both days?
A. 2 hours
B. 2 hours and 5 minutes
C. 2 hours and 25 minutes

81. Jim's cat weighs 8 pounds 7 ounces. Betty's cat weighs 9 pounds 4 ounces. How much do the two cats weigh together?

A. 18 pounds 11 ounces
B. 17 pounds 3 ounces
C. 17 pounds 11 ounces
D. 18 pounds 3 ounce

82. What is 2 minutes and 45 seconds plus 1 minute and 45 seconds?

A. 3 minutes and 30 seconds
B. 4 minutes and 15 seconds
C. 4 minutes and 30 seconds
D. 4 minutes and 45 seconds

83. Victoria has 15 dollars and 67 cents. If she borrows 10 dollars and 58 cents from her dad, how much money will she have altogether?

A. 25 dollars
B. 25 dollars and 25 cents
C. 26 dollars
D. 26 dollars and 25 cents

84. Andy had $9.85. He bought a toy for $5.52. How much money does Andy have left?

A. $3.24
B. $4.33
C. $5.43
D. $15.37

85. Anna had $2.25. She was given $5.50 for her birthday. Anna then spent $4.35 on a new book. How much Money does Anna have now?

A. $1.15
B. $3.25
C. $3.40
D. $7.75

86. Lance has $5.62. If he wants to buy a book that costs $16.95, how much more money will Lance need?

A. $5.93
B. $9.66
C. $11.33
D. $22.57

87. Write the following numbers in expanded notation. Ex. 432 = 400 + 30 + 2

3,402 = _____ + _____ + _____

5,325 = _____ + _____ + _____ + _____

88. Sally is 5 years and 5 months old. Her brother, Kevin, is 8 years and 6 months old. How much older is Kevin than Sally?

A. 2 years and 1 month
B. 2 years and 11 months
C. 3 years and 1 month
D. 3 years and 11 months

89. Stan wants to buy enough paint to cover an area of one wall of his bedroom. The wall is 8 feet high and 10 feet wide. How many square feet will the paint need to cover?

A. 18 square feet
B. 36 square feet
C. 80 square feet
D. 88 square feet

90. Which figure has four sides? (You can look the terms up in a dictionary.)

A. Trapezoid
B. Circle
C. Triangle
D. Pentagon

91.

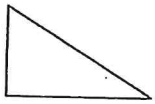

How many right triangles would it take to make a square? Answer the question below, then show your answer by making a drawing.

A. 2
B. 3
C. 4
D. 6

92.

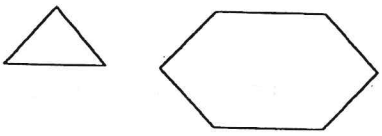

How many triangles would it take to make this hexagon?

A. 2
B. 3
C. 4
D. 6

93.

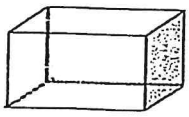

How many vertices are on the cube?

A. 6 vertices
B. 8 vertices
C. 12 vertices

How many edges are on the cube?

A. 6 edges
B. 8 edges
C. 12 edges

How many faces are on the cube?

A. 4 faces
B. 6 faces
C. 8 faces

94. The shape of on orange is similar to a _____.

A. cone
B. cube
C. prism
D. sphere

95. What figure has four triangular faces and one square face?

A. Square prism
B. Triangular prism
C. Triangular pyramid
D. Square pyramid

96.

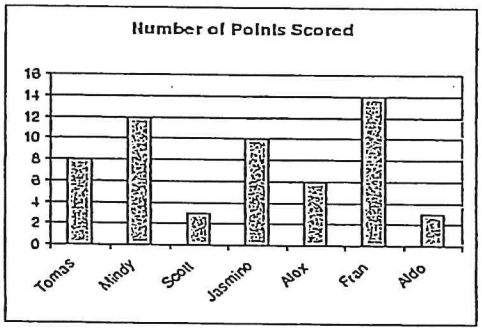

This chart shows how many points were scored by members of a basketball team. How many players scored <u>10 or more</u> points?

A. 1 B. 2 C. 3 D. 4

97.

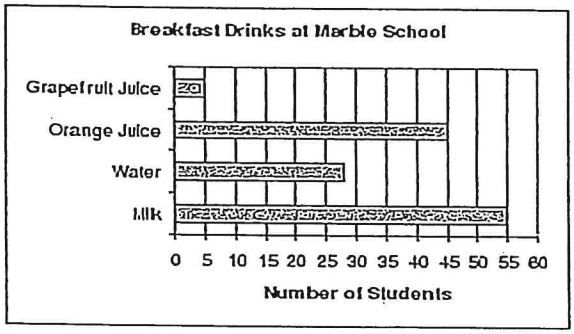

133 fourth grade students were asked what they drink with breakfast in the morning. Here is a bar graph of their responses.

What is the range of this data?

A. 28
B. 50
C. 55
D. 60

What is the mean of this data? You can use a calculator for this.

A. About 133
B. About 33
C. About 28

98.

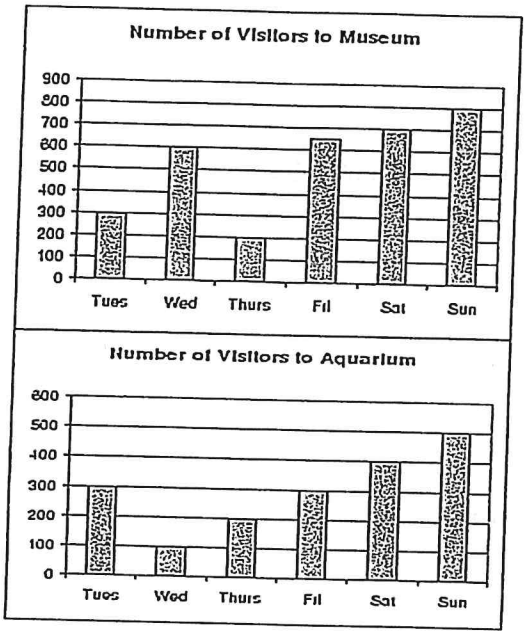

Did the museum or the aquarium have more visitors for the week?

A. Aquarium
B. Museum
C. They are the same.
D. There is not enough information to decide.

99. Solve each of these without using a calculator:

4 x 6 = _____	8 x 8 = _____	2 x 7 = _____
2 x 9 = _____	5 x 5 = _____	9 x 6 = _____
8 x 5 = _____	2 x 2 = _____	3 x 4 = _____
32 ÷ 4 = _____	7 x 7 = _____	56 ÷ 7 = _____
72 ÷ 9 = _____	18 ÷ 2 = _____	3 x 8 = _____
45 ÷ 9 = _____	4 x 4 = _____	8 x 7 = _____
24 ÷ 3 = _____	3 x 3 = _____	3 x 8 = _____
4 x 6 = _____	6 x 6 = _____	1 x 9 = _____

100. What is 500 x 8? Explain how you figured this out, without using a calculator.

101. 23 children are waiting in line for a roller coaster. There are 5 carts that hold 4 people. Will all the children be able to ride together at the same time?

A. Yes
B. No

Explain your answer.

102.

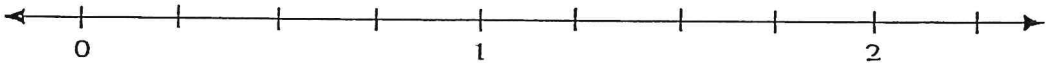

Place the following fractions where they belong on the number line:

2/4 3/4 1/4

103.

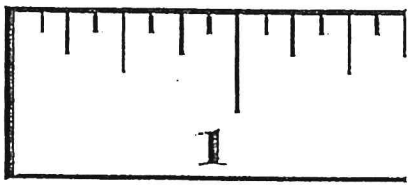

Place these fractions where they belong on the ruler:

1/2 3/4 1/4

104.

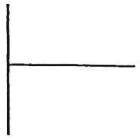

Label the following lines: (You can look the terms up in a dictionary if needed.)

A. Parallel
B. Intersecting
C. Perpendicular

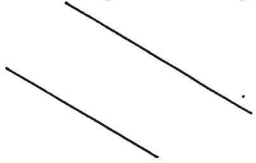

A. Parallel
B. Intersecting
C. Perpendicular

105.

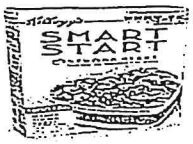

Which two faces of this cereal box appear to be parallel?

A. Top and right side
B. Front and bottom
C. Front and back
D. Bottom and left side

106. Solve the following:

1 x 9 = _____	3 x 6 = _____	9 x 7 = _____	6 x 2 = _____
8 x 6 = _____	2 x 2 = _____	3 x 8 = _____	9 x 9 = _____
24 ÷ 3 = _____	7 x 7 = _____	56 ÷ 7 = _____	4 x 0 = _____
48 ÷ 6 = _____	18 ÷ 6 = _____	7 x 3 = _____	7 x 7 = _____

107.

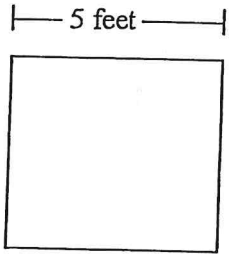

Brent planted vegetables in the square garden pictured below.

What is the area of the garden? (Area = length x width)

A. 10 square feet
B. 20 square feet
C. 25 square feet
D. 55 square feet

108.

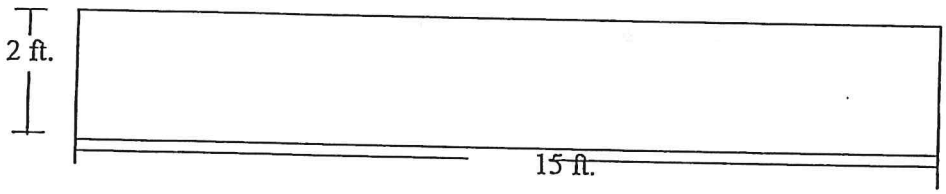

What is the perimeter of the shape pictured below?

A. 17 ft.
B. 19 ft.
C. 30 ft.
D. 34 ft.

What is the area of the picture above?

A. 17 sq. ft.
B. 19 sq. ft.
C. 30 sq. ft.
D. 34 sq. ft.

109. Don wants to buy enough seed to grow grass in the patch of lawn that is 10 feet long and 9 feet wide. How many **square** feet is her patch of lawn? Show your work.

Answer_____

110. Find the products.
Any multiplication problem you do not know quickly please practice on flash cards.

6	4	7	5	12	3	6	3	0	7	5	6	3	8
x2	x4	x2	x4	x0	x5	x3	x8	x8	x3	x5	x4	x9	x3
6	2	3	8	7	12	8	3	11	7	9	4	4	9
x5	x12	x6	x2	x5	x1	x4	x7	x4	x6	x2	x8	x6	x3
4	5	0	5	9	5	2	9	5	11	5	9	7	7
x7	x0	x3	x8	x4	x7	x1	x5	x6	x5	x9	x8	x7	x9
8	6	8	1	9	9	8	1	9	2	1	3	12	1
x8	x6	x7	x2	x6	x9	x6	x9	x1	x5	x1	x4	x3	x3
8	8	12	8	12	5	3	4	2	7	6	2	6	12
x0	x1	x4	x9	x0	x1	x2	x0	x2	x1	x8	x6	x7	x5
8	4	2	9	12	11	2	7	0	6	1	5	3	2
x5	x1	x8	x7	x8	x6	x9	x4	x2	x9	x0	x2	x3	x4
4	12	4	4	1	2	11	6	7	5	2	1	4	11
X9	x6	x2	x3	x4	x3	x7	x1	x8	x3	x7	x8	x5	x4

111. Kayla read a book that was 54 pages long. She read 6 pages each day. Which number sentence below can be used to determine the total number of days it took Kayla to read the entire book?

A. $54 - 6 = ?$
B. $54 \div 6 = ?$
C. $54 + 6 = ?$
D. $54 \times 6 = ?$

112.

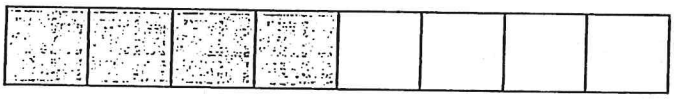

All the sections of the figure below are the same size and shape. What fractional part of the figure is shaded?

A. 0.5
B. 0.25
C. □/□
D. □/□

113. Which of the following fractions has a numerator of 3?

A. 1/□
B. 2/□
C. 3/□
D. □/□□

114. Bonnie and 3 friends shared $2.00 equally. What is the total amount each of them received?

A. $6.00
B. $1.00
C. $0.75
D. $0.50

115. What time was it 3 hours ago if it is now 2:00 pm?

A. 10:00 am
B. 11:00 am
C. 5:00 pm
D. 11:00 pm

116. What is the perimeter of a rectangle that has a length of 6 inches and a width of 5 inches?

A. 11 inches
B. 22 inches
C. 30 inches
D. 36 inches

117. Find the quotients.

2)2	3)9	8)32	7)49	5)10	4)0	1)1	4)8	2)12	9)54	1)3	1)2	2)4	2)14
8)8	7)63	8)40	5)0	4)4	4)12	9)45	9)63	6)6	3)12	1)7	3)0	1)9	
2)16	3)3	3)15	5)20	3)18	3)6	5)15	7)0	9)27	4)16	7)21	4)20	7)28	
8)16	3)21	9)18	4)24	2)6	1)8	5)35	7)35	3)27	6)36	3)24	2)0	4)32	
9)9	4)36	6)42	5)40	8)64	7)14	6)30	8)56	1)5	4)28	7)56	8)24	6)24	

81 ÷ 9= _____	48 ÷ 6 = _____	18 ÷ 6 = _____	42 ÷ 7 = _____
10 ÷ 2 = _____	54 ÷ 6 = _____	36 ÷ 9 = _____	45 ÷ 5 = _____
72 ÷ 8 = _____	8 ÷ 2 = _____	72 ÷ 9 = _____	6 ÷ 1 = _____
25 ÷ 5 = _____	5 ÷ 5 = _____	18 ÷ 2 = _____	30 ÷ 5 = _____
12 ÷ 6 = _____	4 ÷ 1 = _____	48 ÷ 8 = _____	7 ÷ 7 = _____

118. Write the following fractions in decimal form. Remember: • tenths hundredths

4/10 = _____	8/10 = _____	23/100= _____	56/100= _____
8/100 = _____	5/10 = _____	66/100= _____	2/10 = _____

119. Find the sum or difference: Watch signs! When subtracting think: "Bottom bigger better borrow"

135	546	71	50	304	63	426
+479	+137	- 18	-26	+235	-42	-135
17	54	135	3.2	8.8	8.1	4.8
+18	-39	- 53	+2.8	+1.3	-5.7	-2.6
2.29	553	113	86	8.04	13.06	8.9
- 0.43	- 86	+54	+73	- 0.56	+6.72	- 4.7

120. Match the following: Draw a line to make a match.

Four tenths	.08
Eight hundredths	.3
64 hundredths	.4
3 tenths	.64

121. Write the following in fraction and decimal form:

Eight tenths = _____ = _____

Twenty-seven hundredths = _____ = _____

Five hundredths = _____ = _____

Five tenths = _____ = _____

122. Brent and Monique watched a movie without a break. The movie started at 1:15 p.m. and ended at 2:45 p.m. How long was the movie?

A. 1 hour 15 minutes
B. 1 hour 30 minutes
C. 1 hour 45 minutes
D. 4 hours

123. Which of the following is true?

A. 25 meters > 25 centimeters
B. 25 meters < 25 centimeters
C. 250 centimeters > 25 meters
D. 25 centimeters = 25 meters

124. Which shape has 12 edges, 8 vertices, and 6 faces?

A. Triangular prism
B. Triangular pyramid
C. Rectangular prism
D. Rectangular pyramid

125. Write the number 365 thousand 243 in standard form. _____

126. Write the following number in standard form: 3,000 + 500 + 30 + 2 = _____

127. Write the following number in standard form: 5,000 + 200 + 3 = _____

128. Write the following in expanded notation: 8,325 = _____

129. Write the following in expanded notation: 6,023 = _____

CONGRATULATIONS!!! You have completed the summer math packet. You are now ready for 4th grade success! Please turn this packet into your 4th grade teacher, the first week of school.

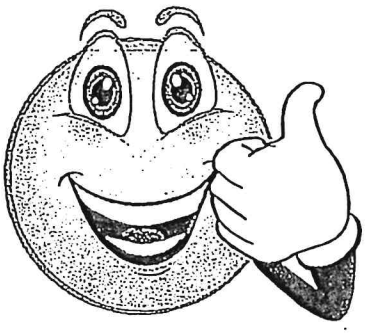